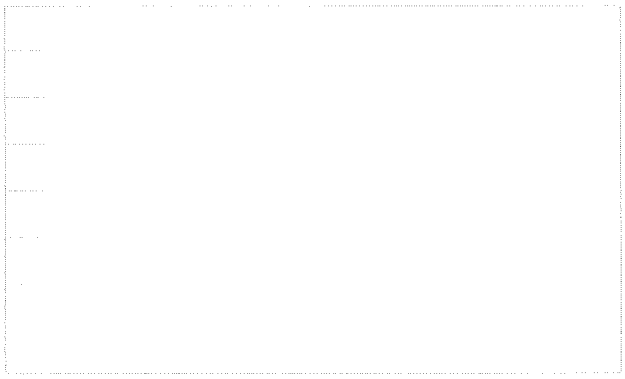

Draw horizontal lines.

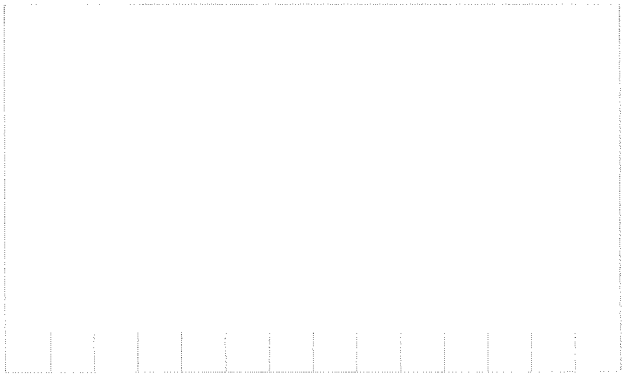

Draw vertical lines.

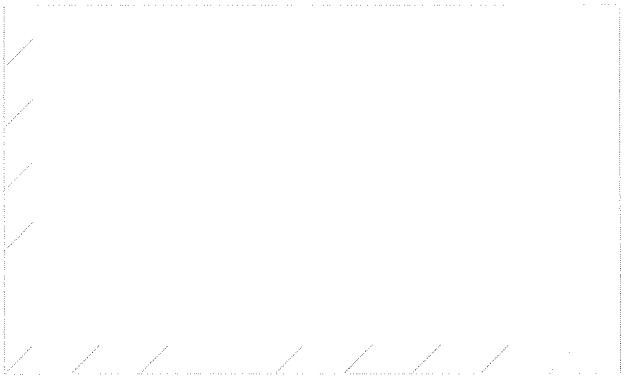

Draw lines 45° to the right.

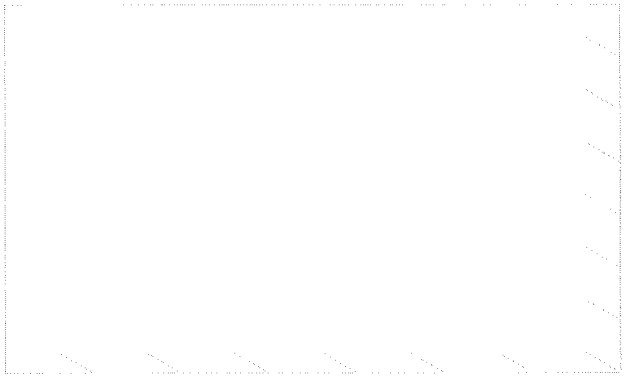

Draw lines 30° to the left.

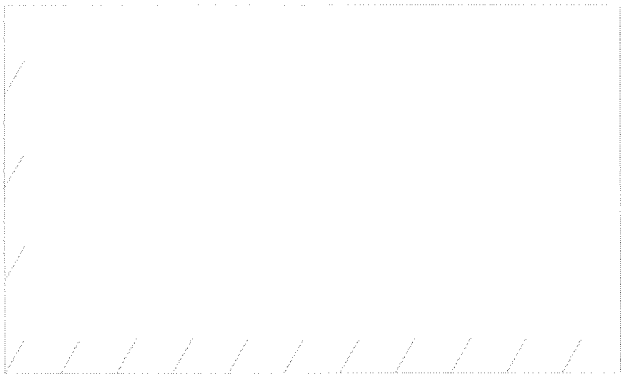

Draw lines 60° to the right.

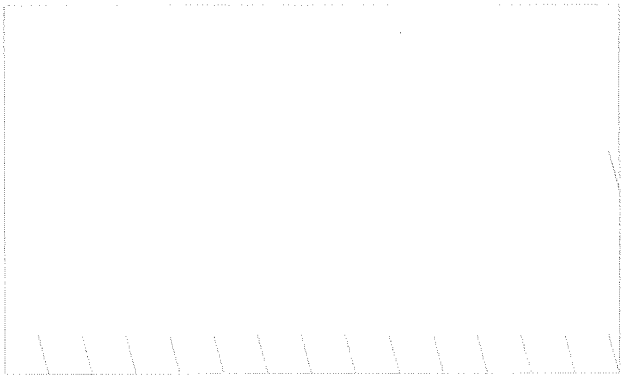

Draw lines 75° to the left.

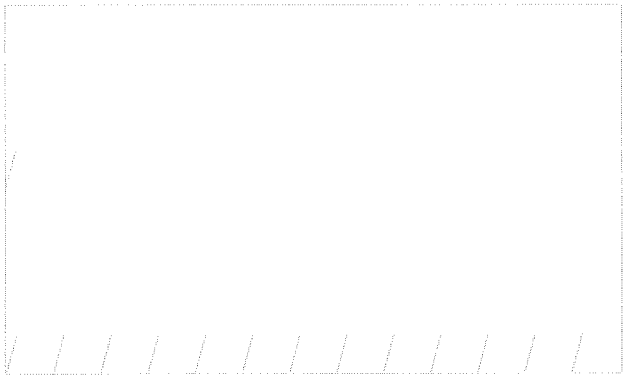

Draw lines 75° to the right.

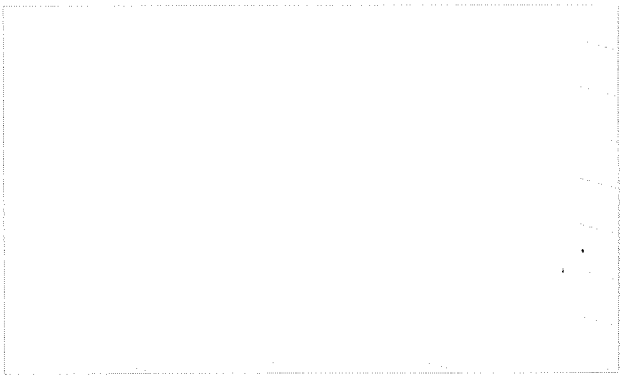

Draw lines 15° to the left.

NAME	INSTRUMENT DRAFTING	DATE	PROBLEM 2–5

Copyright by Goodheart-Willcox Co., Inc.